Count by Twos

Fill in the missing numbers on the bubbles.

2	4	6	____
____	____	____	16
____	____	____	____
____	____	____	32

If there were three more bubbles, what number would be on the last bubble? ____

Copyright 2008-2009 Education.com

Created by : education.com
www.education.com/worksheets